Dear students share your proportion ability of drawing 2 people who are associated with this material.. like 2 people who are carrying the material

in any dress code or wearing any kind of clothing of your choice with relaxant background

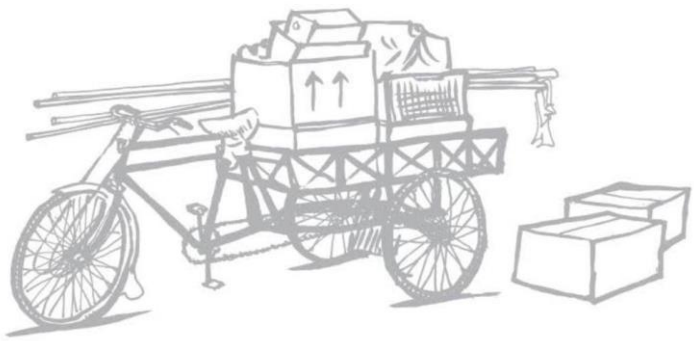

Q.54

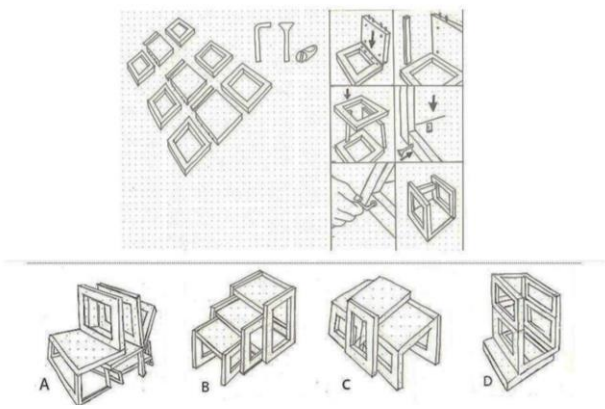

Which of the options can be made by following the instructions given in the image below?

Q.50

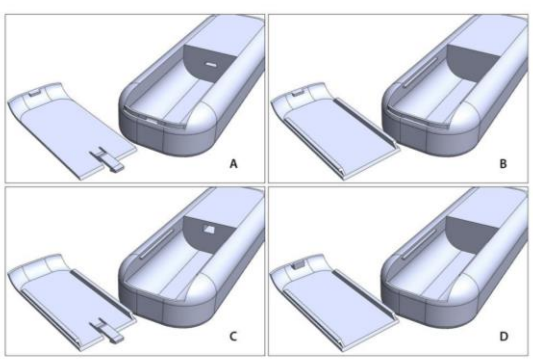

The options show designs for a remote control and its battery cover. Which design will be feasible?

Q.42

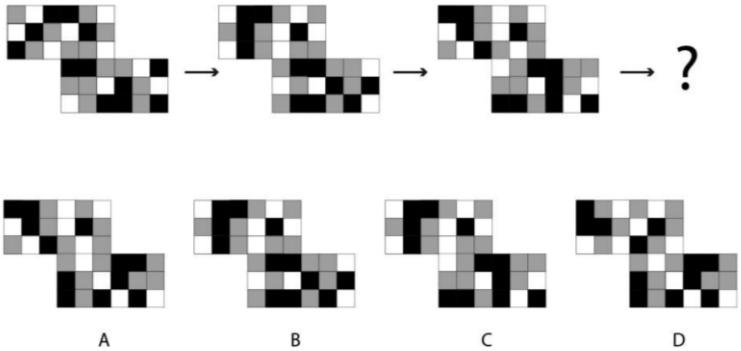

Q.41

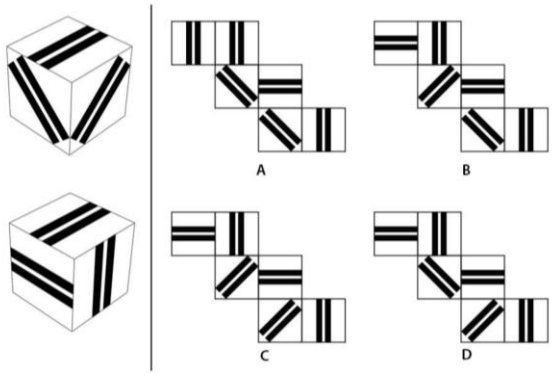

Shown on the left are all the 6 faces of a cube. Which option can be folded into this cube?

Q.39

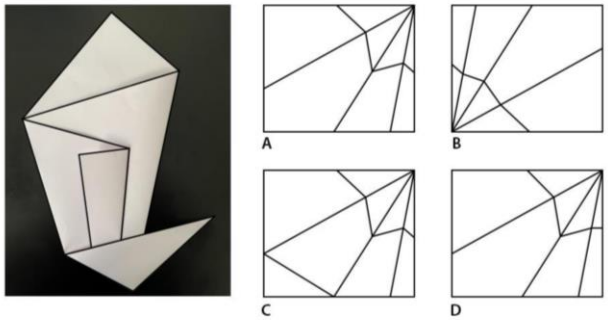

Which of the options shown on the right, when folded at the lines, will resemble the paper shown on the left?

Q.66

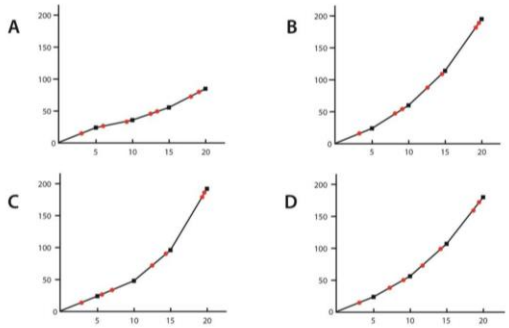

India and Australia are playing the finals of World Cup T20 cricket match. India won the toss and decided to bat. At the end of 5 overs, India scored 24 runs with one wicket down. From there on, in every 5 overs, India scored 50% more runs than the previous 5 overs and lost two wickets. From the options, identify the correct graph that shows India's final score.

Q.64

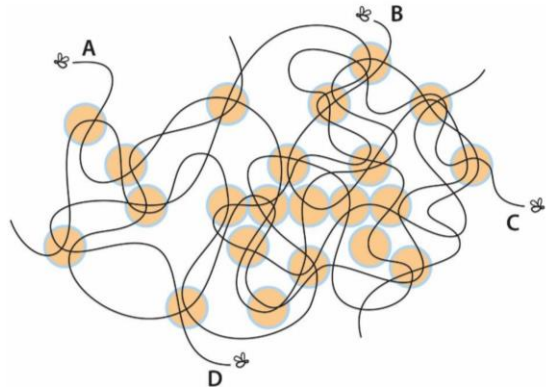

Shown below are trajectories of 4 flies over the juice glasses. Identify the fly that crossed over the maximum number of glasses.

Q.63

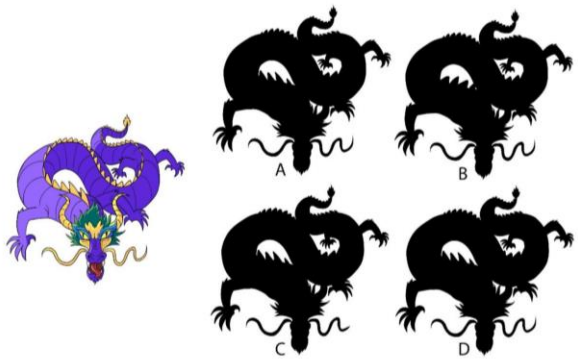

Identify the correct silhouette of the coloured dragon.